Name: .....

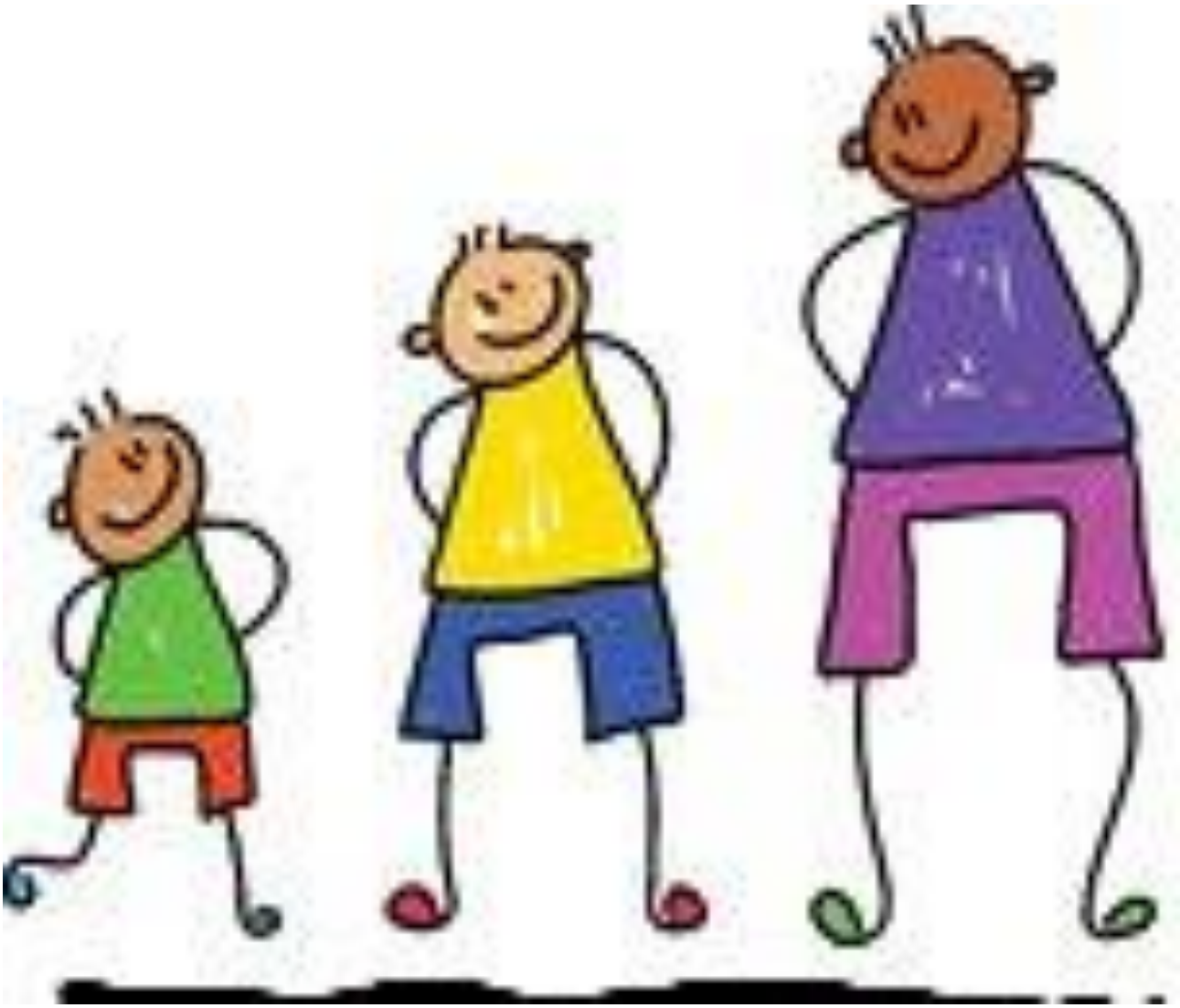

Instructions: Look at the children. Circle the tallest child. Put an X on the tall child. Draw a line through the taller child.

tall **taller** **tallest**

MINISTRY OF EDUCATION

Name: .....

Instructions: Draw trees to show **tall, taller** and **tallest**. Colour your trees. Complete the words

tall	**taller**	**tallest**
t _ _	**t _ _ _ _ _**	**t_ _ _ _ _ _**

Year 2 Week 1 Day 2

Name: .....

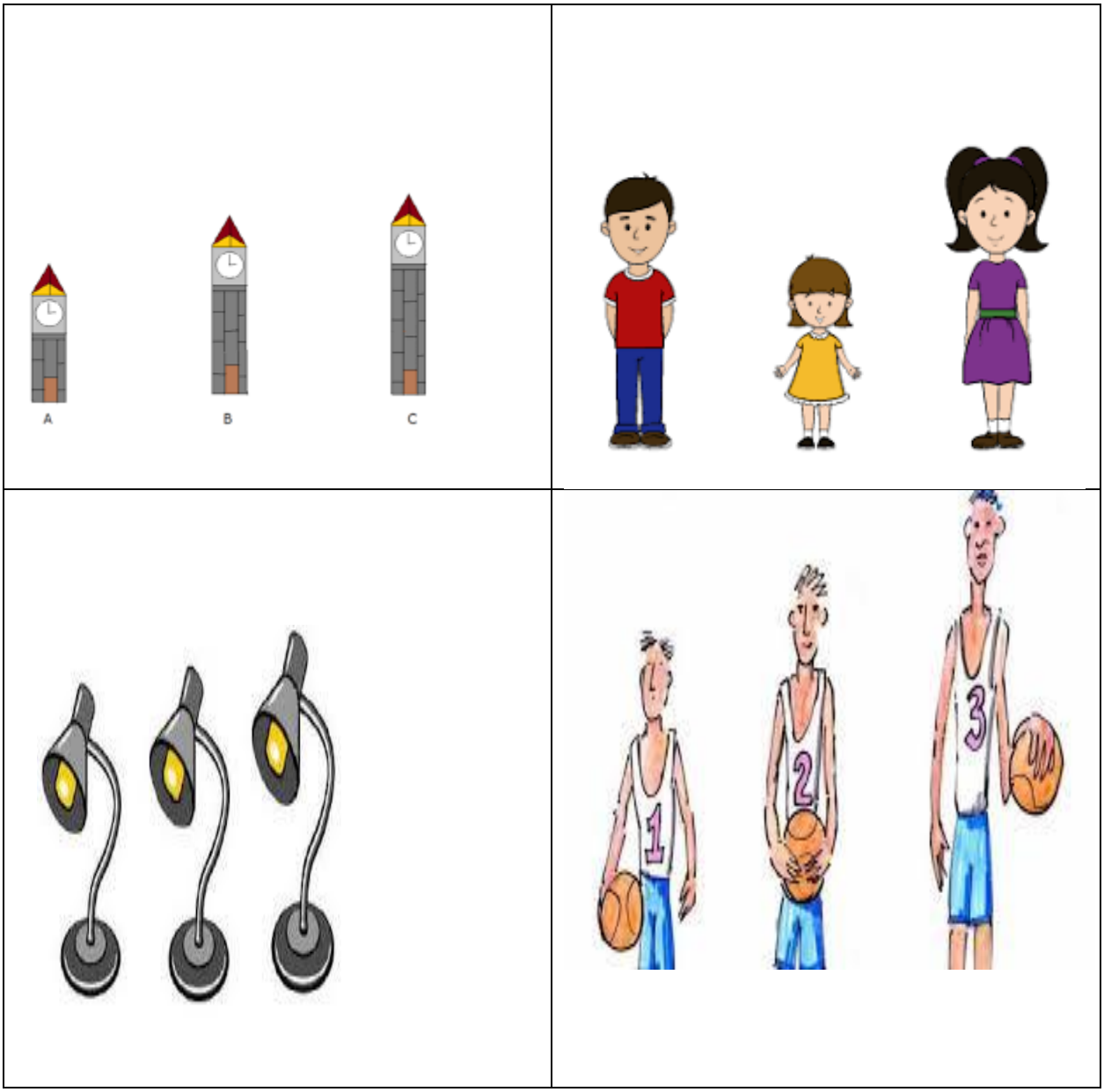

Instructions: Circle to show tall**.** Place a **x** on the tallest.

Year 2 Week 1 Day 3

Name: .....

Instructions: Identify the **tall, taller** and **tallest** ladder. Write the names that best describes each picture according to the height.

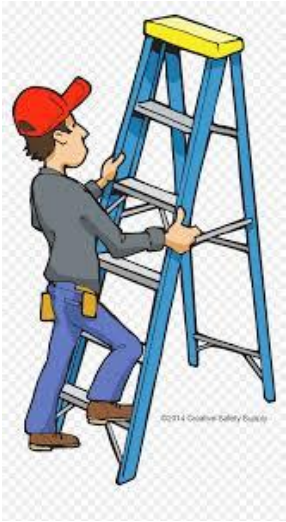	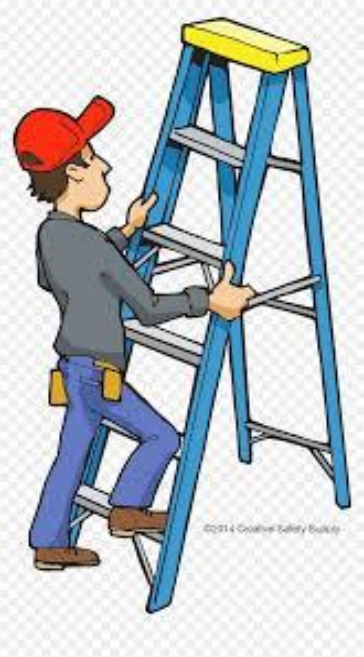	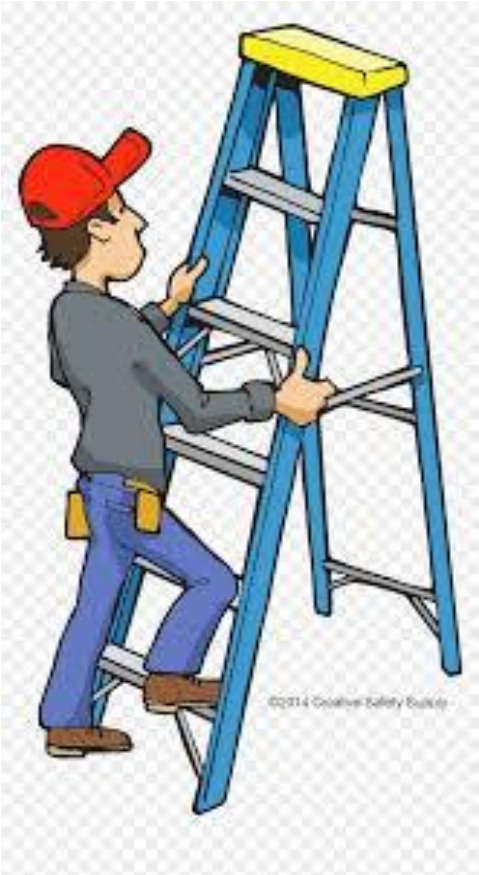
_ _ _	_ _ _ _ _ _	_ _ _ _ _ _ _

Name: .....

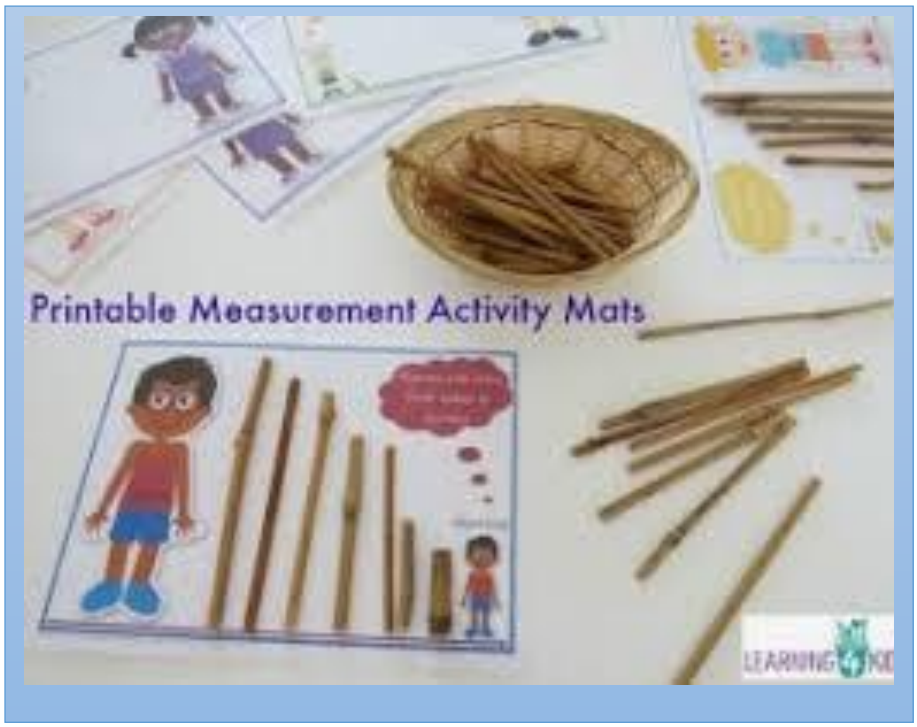

What to do?

1. Measure pieces of pointer to show tall, taller and tallest
2. Identify the tall, taller and tallest tree in your surrounding

Example:

Year 2 Week 1 Day

Name: .....

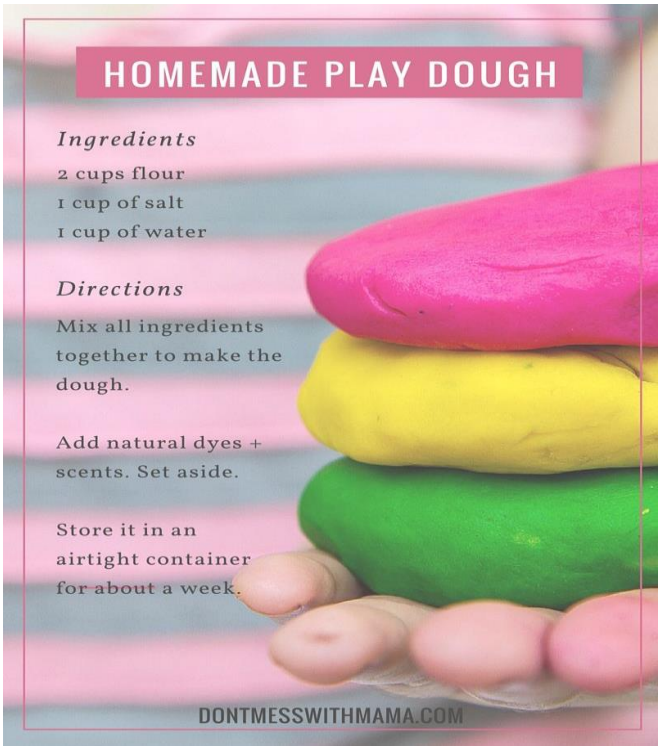

Instruction: Using play dough, make items/objects to show **tall, taller** and **tallest**

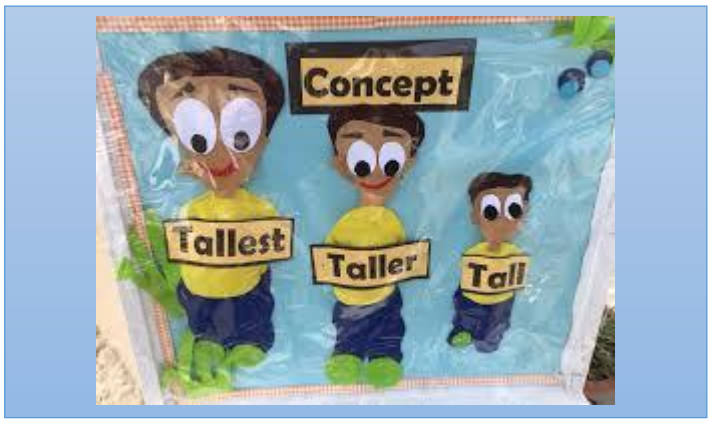

Here is how:

----------→

Year 2 Week 1 Day 5